



لون . اجمع


$6 + 1 = 7$




$7 + 1 =$




$3 + 6 =$




$8 + 1 =$




$5 + 3 =$




$2 + 5 =$



$4 + 4 =$



$6 + 3 =$



اجمع. صل بناتج المجموع

$5+2$

$5+3$

$5+4$

$5+5$

$5+6$

$5+7$

$5+8$

9

8

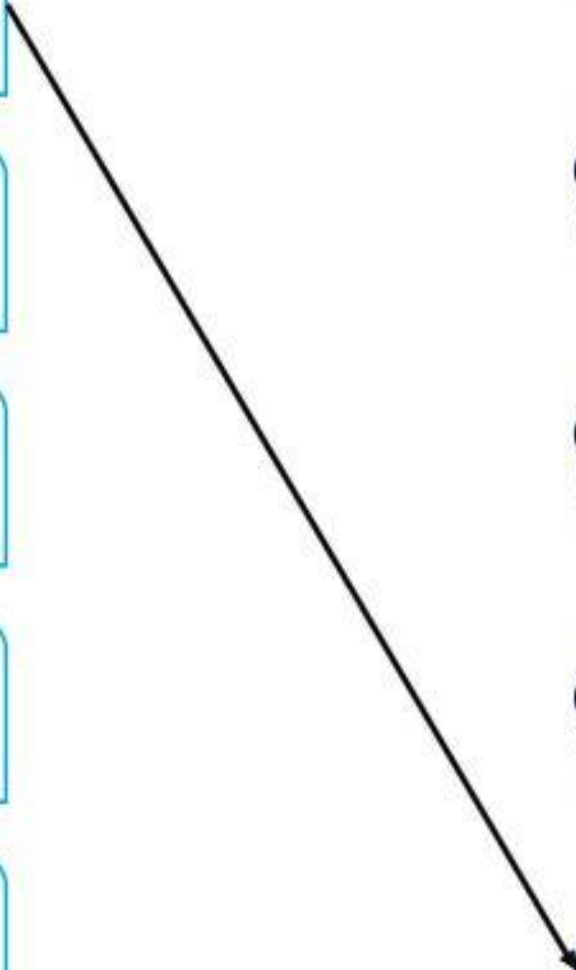
11

13

7

10

12



اجمع . ضع دائرة على الناتج



1

+

3

=

5

4

3



2

+



4

=

6

5

2



2

+

2

=

4

6

9



5

+

1

=

3

6

8



3

+

2

=



1

9



5

اكتب الجملة العددية . اجمع



_____ + 
_____ =


_____ + 
_____ =



_____ + 
_____ =


_____ + 
_____ =



_____ + 
_____ =



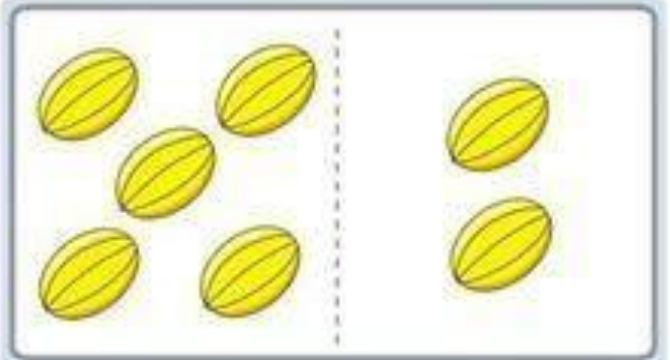
$$6 + 3 = \square$$



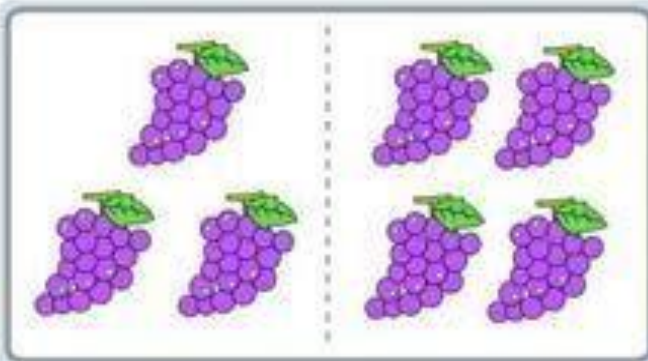
$$8 + 1 = \square$$



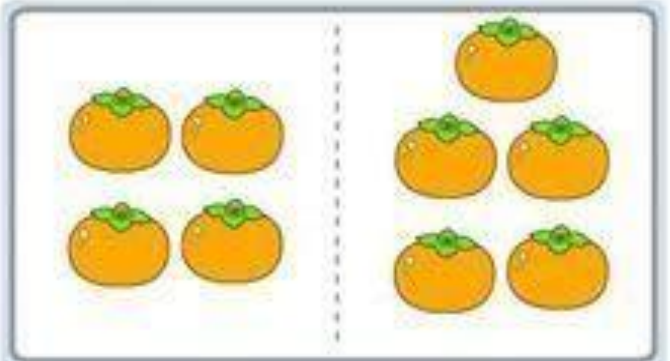
$$5 + 3 = \square$$



$$5 + 2 = \square$$





$$3 + 4 = \square$$





$$4 + 5 = \square$$

 +  = 3



+ = 3

 +  =



+ =

 +  =



+ =

 +  =



+ =

 +  =



+ =

 +  =

+ =


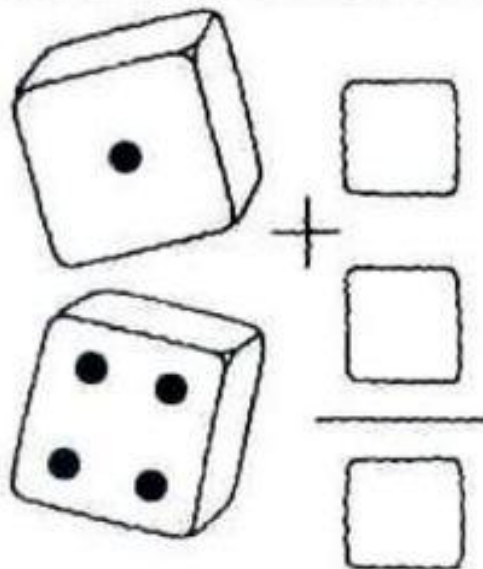
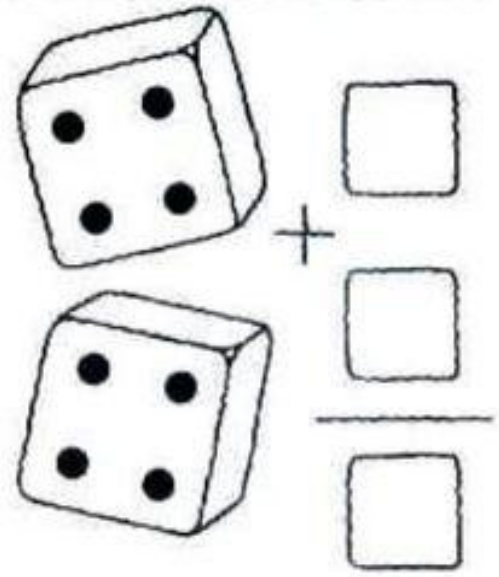
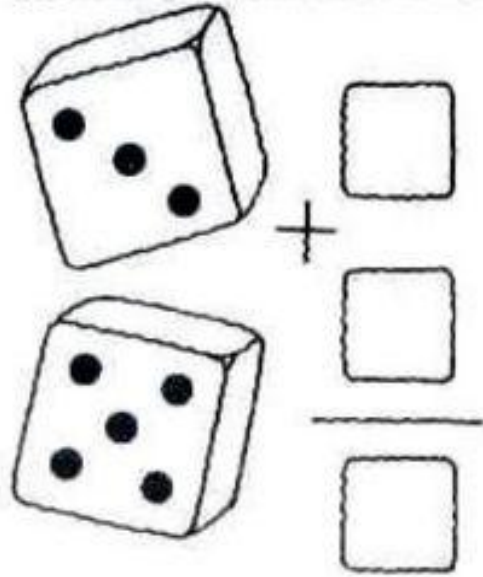
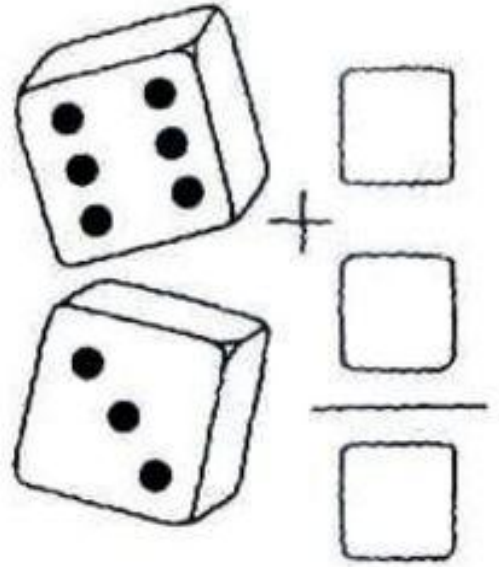
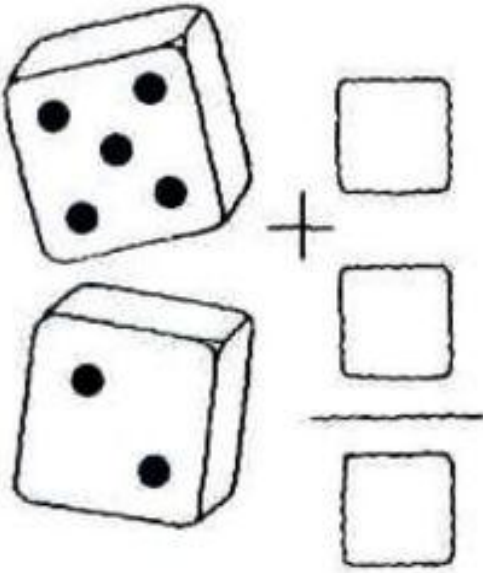
 +  =

+ =

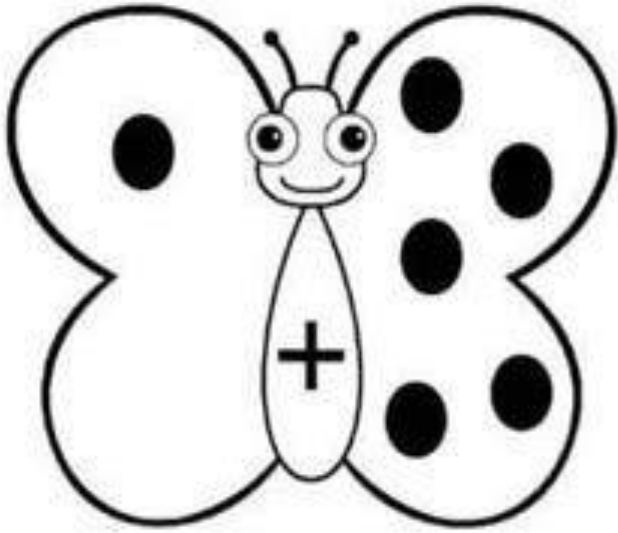
 +  =

+ =


اجمع عدد النقاط الموجودة على المكعب .



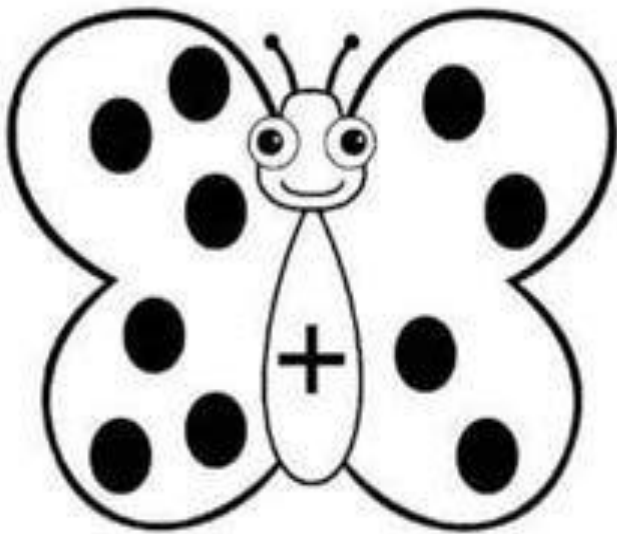
اجمع عدد النقاط الموجودة على الفراشة




$$\square + \square = \square$$



$$\square + \square = \square$$



$$\square + \square = \square$$



$$\square + \square = \square$$